The City School

North Nazimabad Boys Campus

Date: 23-09-2015
Class: 10th
Section: C-S-N-E
Name of teacher: Mr.Mohsin Zaki

Q1. What is the reading on the vernier calipers below?

(a)

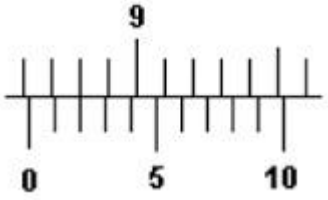

(b)

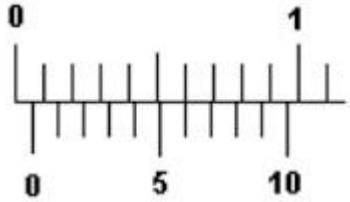

(c)

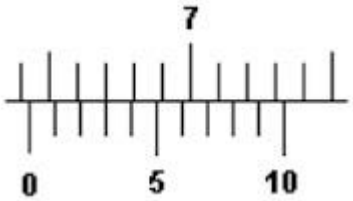

(d)

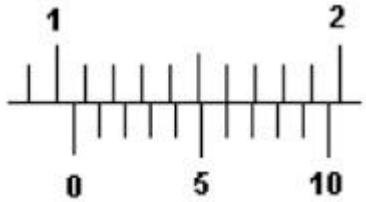

(e)

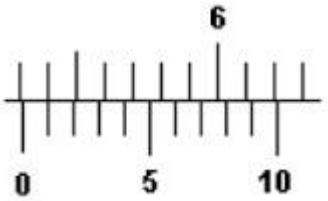

(f)

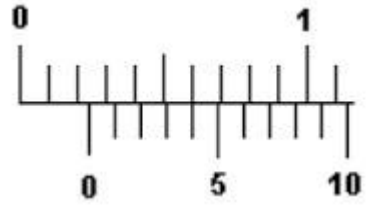

(g)

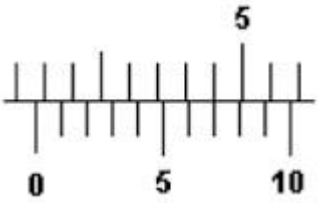

Q2. What is the reading on the micrometer below?

(a)

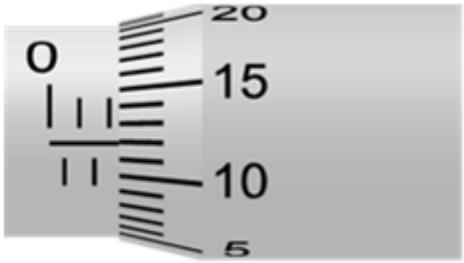

(b)

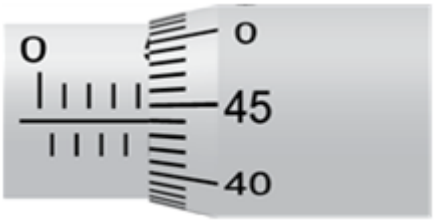

(c)

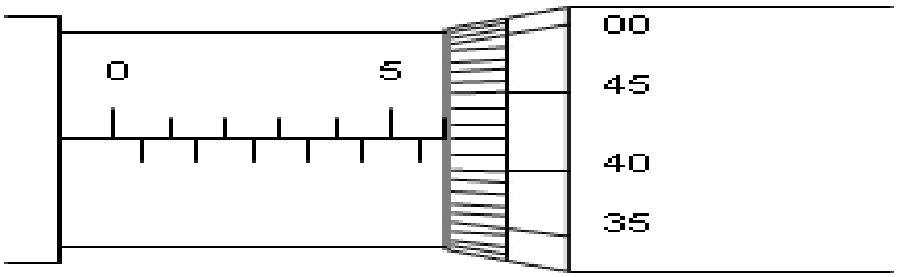

(d)

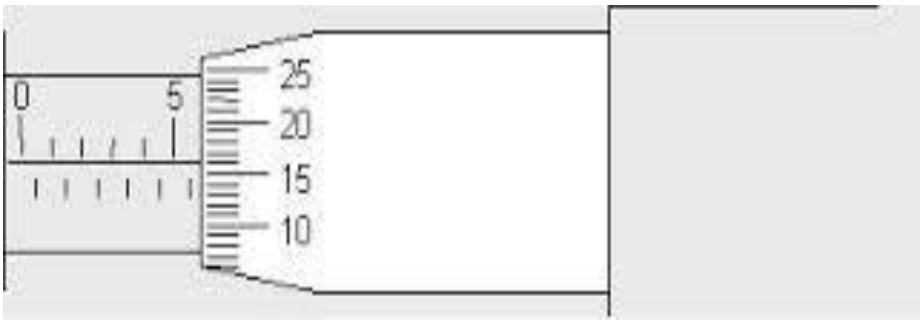

(e)

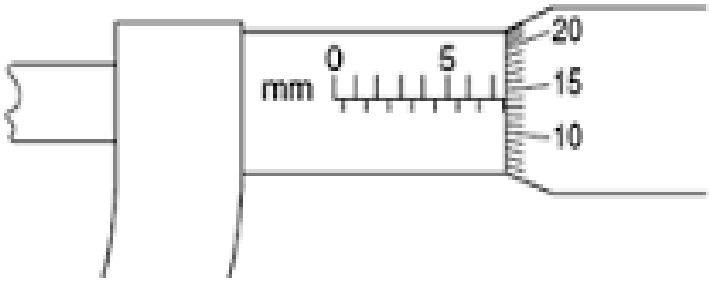